UNIVERSITY OF CAMBRIDGE INTERNATIONAL EXAMINATIONS
International General Certificate of Secondary Education

BIOLOGY

Paper 2

0610/02

October/November 2006

Candidates answer on the Question Paper.
No Additional Materials are required

1 hour 15 minutes

Candidate Name

Centre Number

Candidate Number

READ THESE INSTRUCTIONS FIRST

Write your Centre number, candidate number and name on all the work you hand in.

Write in dark blue or black pen.

You may use a pencil for any diagrams or graphs.

Do not use staples, paper clips, highlighters, glue or correction fluid.

DO **NOT** WRITE IN THE BARCODE.

DO **NOT** WRITE IN THE GREY AREAS BETWEEN THE PAGES.

Answer **all** questions.

At the end of the examination, fasten all your work securely together.

The number of marks is given in brackets [ ] at the end of each question or part question.

For Examiner's Use	
1	
2	
3	
4	
5	
6	
7	
8	
9	
Total	

This document consists of **17** printed pages and **3** blank pages.

IB06 11_0610_02/4RP
© UCLES 2006

UNIVERSITY of CAMBRIDGE
International Examinations

https://xtremepape.rs/

For Examiner's Use

1 Four of the classes of vertebrates and five possible descriptions of these classes are shown below.

Draw a straight line to match each class of vertebrate to its description.

class of vertebrate	description
	body with naked skin, two pairs of limbs
bird	
	body with hair, two pairs of limbs
fish	
	body with feathers, one pair of wings
mammal	
	body with scales, with fins
reptile	
	body with scaly skin, two pairs of limbs or no limbs

Fig. 1.1

[Total: 4]

https://xtremepape.rs/

For Examiner's Use

2 **(a)** Many communities treat their sewage and release non-polluting water into a local river.

What is meant by the term *sewage*?

.....

.....

..... [2]

(b) Sometimes the sewage treatment works cannot deal with all of the sewage and untreated material is released into the river.

Suggest the likely effects of releasing untreated sewage into a river.

.....

.....

.....

.....

.....

..... [4]

[Total: 6]

https://xtremepape.rs/

For Examiner's Use

3

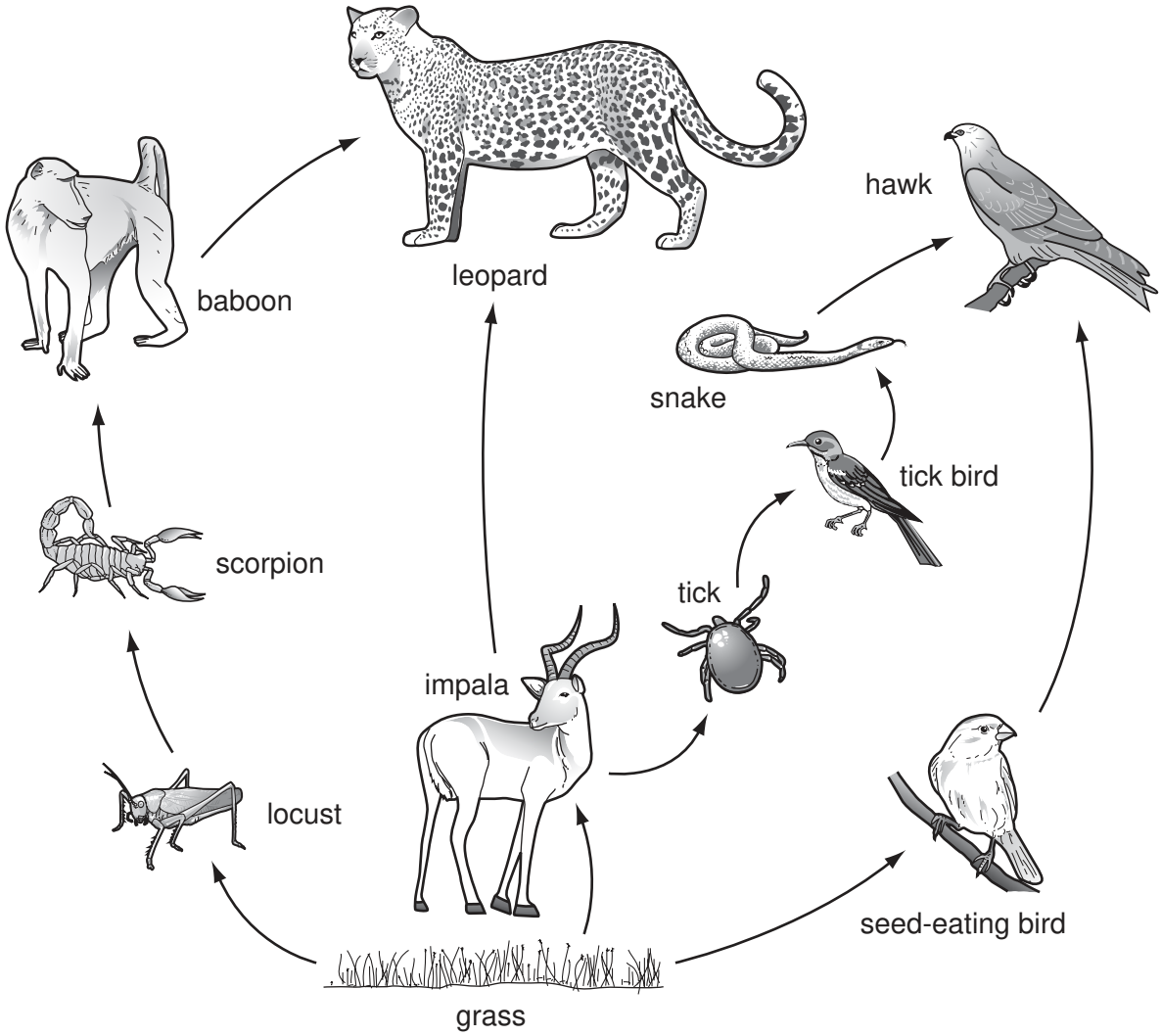

Fig. 3.1

Fig. 3.1 shows a food web from the African grasslands.

(a) **(i)** Name an organism from this food web that is a

primary consumer ..... [1]

tertiary (third level) consumer ..... [1]

producer ..... [1]

(ii) Using information only from Fig. 3.1, complete the food chain.

..... → ..... → ..... → ..... → leopard [1]

https://xtremepape.rs/

For Examiner's Use

(b)

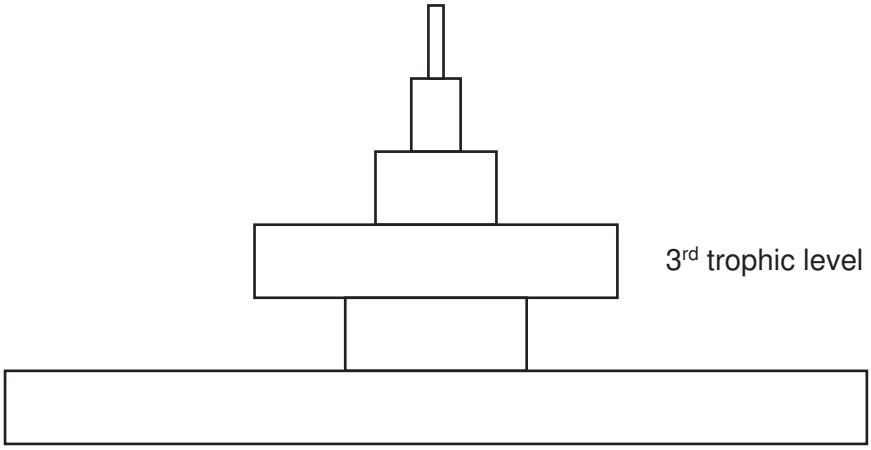

Fig. 3.2

Fig. 3.2 shows a pyramid of numbers for a food chain from this food web.

Which organism in the food web would occupy the 3rd trophic level in this pyramid of numbers?

..... [1]

(c) In some years a plague of locusts occurs.

Predict and explain what could happen to the population of baboons when this occurs.

.....

.....

.....

.....

.....

..... [4]

[Total: 9]

https://xtremepape.rs/

For Examiner's Use

4 A survey of berries from a number of bushes of one species in a school grounds showed variation in their mass. Berries were collected at random and 50 had their mass determined. Table 4.1 shows the results of their investigation.

Table 4.1

mass of berry / g				
1.3	0.6	1.6	1.3	1.2
1.0	1.3	1.2	0.4	1.1
1.3	0.9	0.4	1.4	1.2
1.0	1.0	0.6	1.5	1.2
1.1	0.5	1.1	1.3	1.1
0.3	1.3	0.5	1.2	0.5
1.1	1.3	1.0	0.6	1.4
1.4	1.2	1.4	1.2	1.3
0.6	1.3	1.2	0.7	1.2
0.5	0.6	1.3	1.3	1.4

(a) (i) Complete Table 4.2 for the number of berries of mass 1.2 g and 1.3 g.

Table 4.2

mass of berry / g	number of individuals
0.3	1
0.4	2
0.5	4
0.6	5
0.7	1
0.8	0
0.9	1
1.0	4
1.1	5
1.2	
1.3	
1.4	5
1.5	1
1.6	1

[2]

https://xtremepape.rs/

For Examiner's Use

(ii)

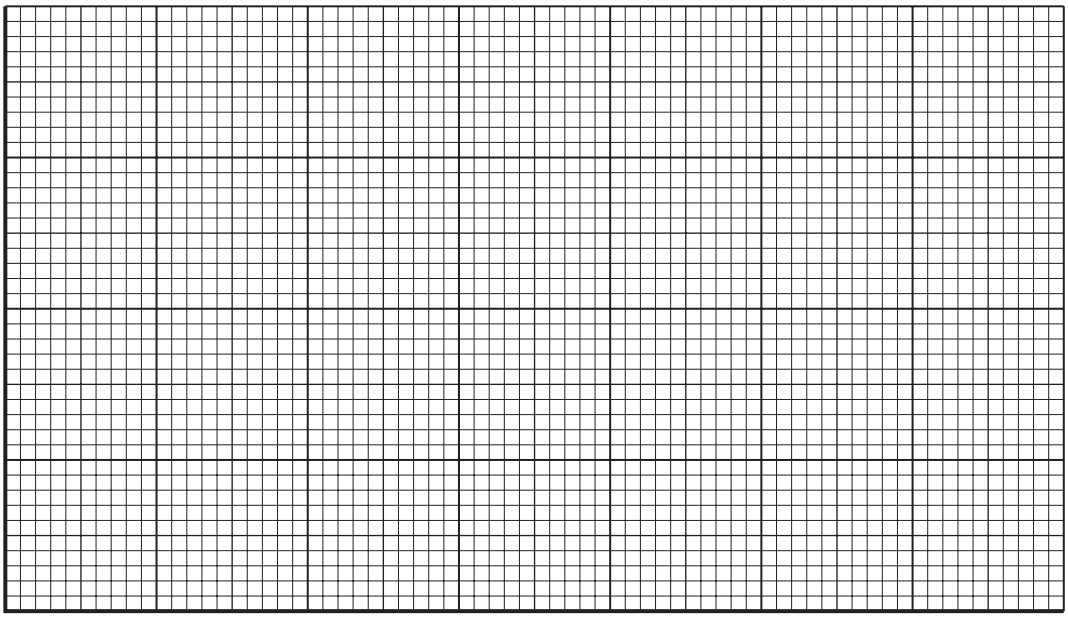

Plot on the grid below the data in Table 4.2 as a histogram.

mass of berry / g

[5]

(b) State, with a reason, the type of variation illustrated by the berries with masses between 0.3 g and 0.7 g.

.....

.....

..... [2]

[Total: 9]

https://xtremepape.rs/

For Examiner's Use

5

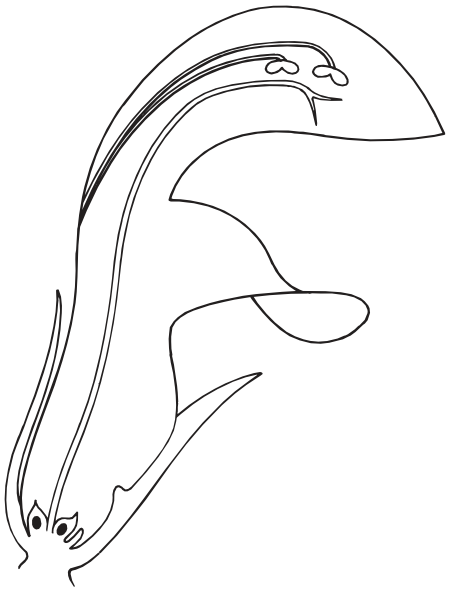

Fig. 5.1

(a) Fig. 5.1 shows a dicotyledonous flower in section.

Label on Fig. 5.1 using label lines

(i) a petal, [1]

(ii) a sepal, [1]

(iii) a stamen. [1]

(b) Table 5.1 shows one difference between insect-pollinated flowers and wind-pollinated flowers. Complete Table 5.1 by listing **three** more differences.

Table 5.1

insect-pollinated flowers	wind-pollinated flowers
bright coloured petals	green petals that are not obvious

[3]

https://xtremepape.rs/

For Examiner's Use

(c) **(i)** State where pollination happens in a flower.

..... [1]

(ii) State where fertilisation happens in a flower.

..... [1]

QUESTION 5 CONTINUES ON PAGE 10

https://xtremepape.rs/

For Examiner's Use

(d)

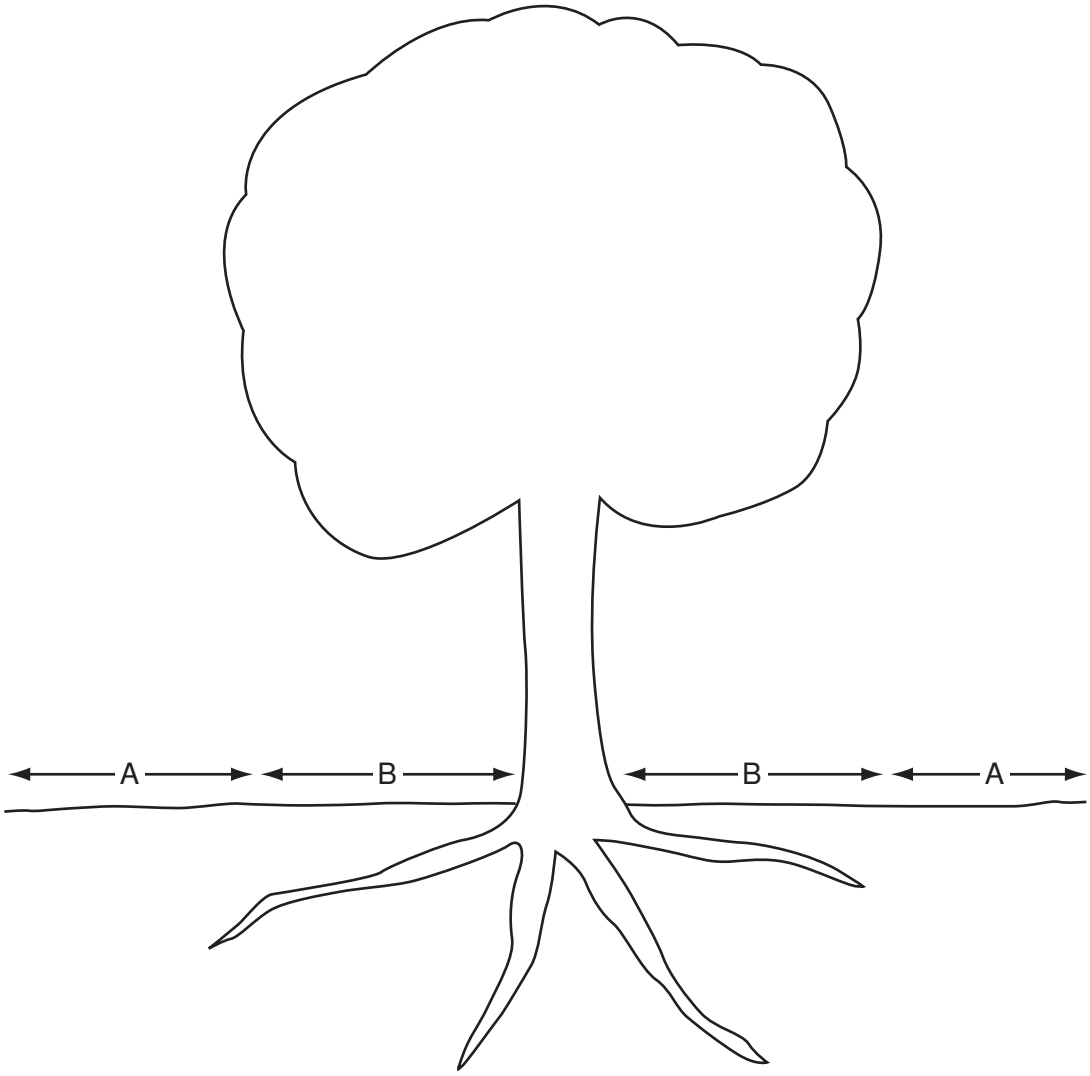

Fig. 5.2

Fig. 5.2 shows a tree and the surrounding ground where seeds may land when they are dispersed from the tree.

Suggest reasons why seeds landing in area A are more likely to grow into young trees than those landing in area B.

.....

.....

.....

.....

.....

..... [4]

[Total: 12]

https://xtremepape.rs/

BLANK PAGE

QUESTION 6 IS ON PAGE 12

https://xtremepape.rs/

For Examiner's Use

6

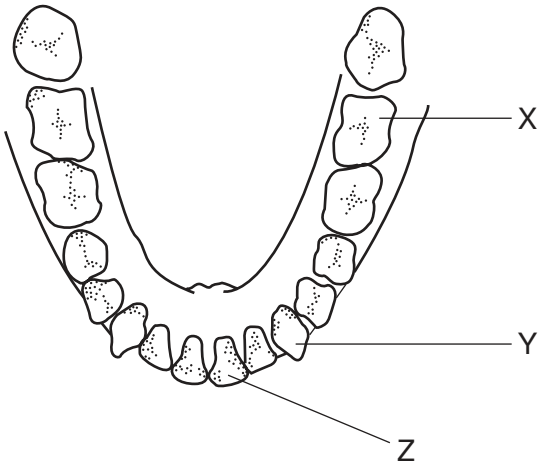

Fig. 6.1

Fig. 6.1 shows the teeth in the lower jaw of an adult human.

(a) **(i)** Name the teeth labelled **X**, **Y** and **Z**.

X .....

Y .....

Z ..... [3]

(ii) Describe the functions of teeth **X** and **Z**.

X .....

.....

Z .....

..... [2]

(b) Name **one** mineral and **one** vitamin that are essential for the healthy development of teeth.

mineral .....

vitamin ..... [2]

https://xtremepape.rs/

For Examiner's Use

(c)

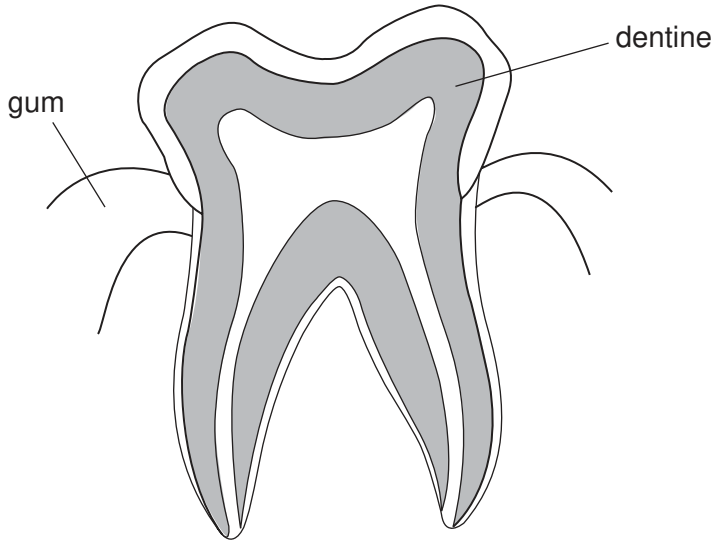

Fig. 6.2

Fig. 6.2 shows a section through a tooth.

(i) Tooth decay is caused by bacteria getting into the dentine. Explain how bacteria can enter the dentine.

.....

.....

.....

..... [3]

(ii) List three actions you could take to reduce the risk of tooth decay.

1 .....

.....

2 .....

.....

3 .....

..... [3]

[Total: 13]

https://xtremepape.rs/

For Examiner's Use

7 **(a)** Describe two ways in which arteries differ in structure from veins.

1 .....

.....

2 .....

..... [2]

(b) **(i)** Name the artery that carries blood with a low oxygen concentration.

..... [1]

(ii) State in which organ urea is added to the blood and in which organ it is removed from the blood.

urea added to blood .....

urea removed from blood ..... [2]

(c) **(i)** State how many times a red blood cell must pass through the heart when it travels from the lungs and returns to the lungs.

..... [1]

(ii) The heart beats more than 100 000 times every day. It is vital that the heart remains healthy.

List three ways of keeping your heart healthy.

1 .....

.....

2 .....

.....

3 .....

..... [3]

[Total: 9]

https://xtremepape.rs/

BLANK PAGE

QUESTION 8 IS ON PAGE 16

https://xtremepape.rs/

For Examiner's Use

8

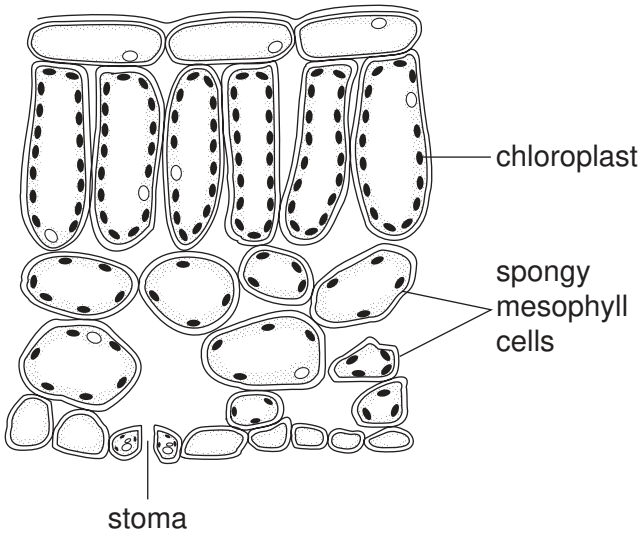

Fig. 8.1

(a) Fig. 8.1 shows a section through a leaf. A leaf is designed for photosynthesis and this process provides a supply of simple sugars for a plant.

(i) State the function of the chloroplasts in photosynthesis.

.....

..... [1]

(ii) Describe and explain the advantage of the distribution of the chloroplasts as shown in Fig. 8.1.

.....

.....

..... [2]

(iii) Suggest the function of the stomata and the spaces between the spongy mesophyll cells in the process of photosynthesis.

.....

.....

.....

..... [3]

https://xtremepape.rs/

For Examiner's Use

(b) **(i)** Name the tissue that transports the sugars made by photosynthesis to other parts of the plant.

..... [1]

(ii) Name the mineral ion that is used to form proteins.

..... [1]

[Total: 8]

https://xtremepape.rs/

For Examiner's Use

9

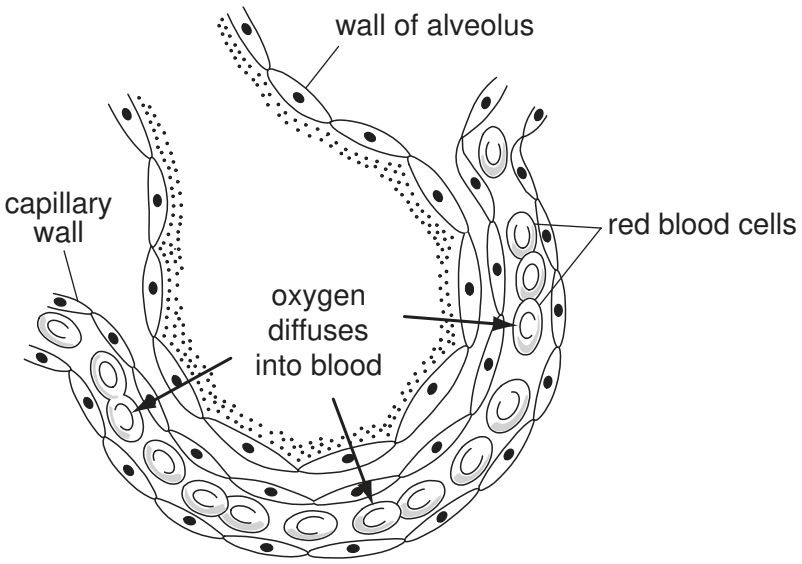

Fig. 9.1

Fig. 9.1 shows an alveolus in which gaseous exchange takes place.

(a) **(i)** Define the term *diffusion*.

.....

.....

..... [2]

(ii) State what causes oxygen to diffuse into the blood from the alveoli.

.....

..... [1]

(iii) List three features of gaseous exchange surfaces in animals, such as humans.

1 .....

.....

2 .....

.....

3 .....

..... [3]

https://xtremepape.rs/

For Examiner's Use

(b) **(i)** At high altitudes there is less oxygen in the air than at sea level.
Suggest how this might affect the uptake of oxygen in the alveoli.

.....

.....

..... [2]

(ii) In the past some athletes have cheated by injecting themselves with extra red blood cells before a major competition.
Predict how this increase in red blood cells might affect their performance.

.....

.....

..... [2]

[Total: 10]

https://xtremepape.rs/

BLANK PAGE

Permission to reproduce items where third-party owned material protected by copyright is included has been sought and cleared where possible. Every reasonable effort has been made by the publisher (UCLES) to trace copyright holders, but if any items requiring clearance have unwittingly been included, the publisher will be pleased to make amends at the earliest possible opportunity.

University of Cambridge International Examinations is part of the University of Cambridge Local Examinations Syndicate (UCLES), which is itself a department of the University of Cambridge.

https://xtremepape.rs/